NAME _____ DATE _____

CAMPARING THE NUMBERS

Count the objects and fill in the number bond and place value chart. Complete the sentences to add the tens and ones.

1) 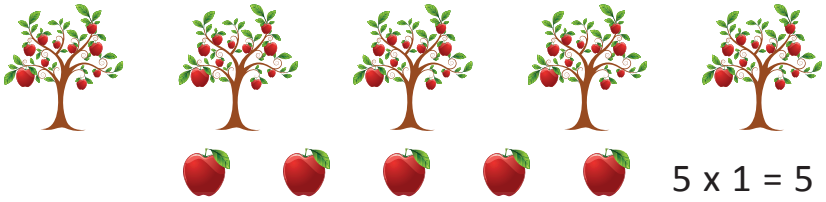

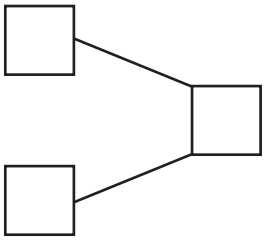

5 x 10 = 50

5 x 1 = 5

50 + 5 = ____.

How much 55 is more than 50 ? Ans: ____.

2) 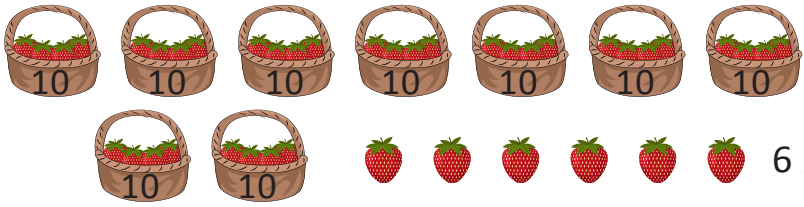

9 x 10 = 90

6 x 1 = 6

Tens	Ones

90 + 6 = ____.

How much 96 is more than 90 ? Ans: ____.

3) 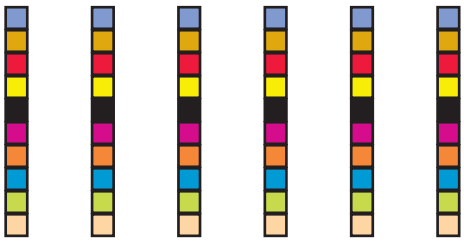

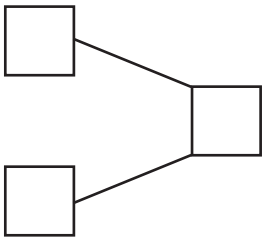

6 x 10 = 60

1 x 1 = 1

60 +1 = ____.

How much 61 is more than 60 ? Ans: ____.

4) 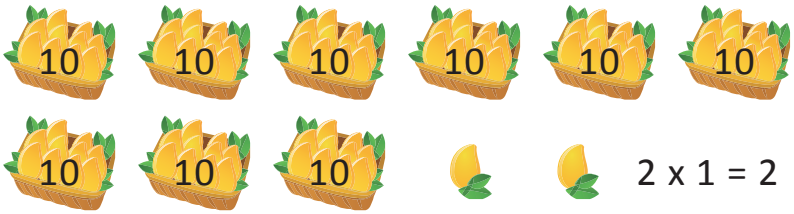

9 x 10 = 90

2 x 1 = 2

Tens	Ones

90 + 2 = ____.

How much 92 is more than 90 ? Ans: ____.

edubuzzkids.com © 2013. All Rights Reserved.